Biology Name _____

Plant Parts

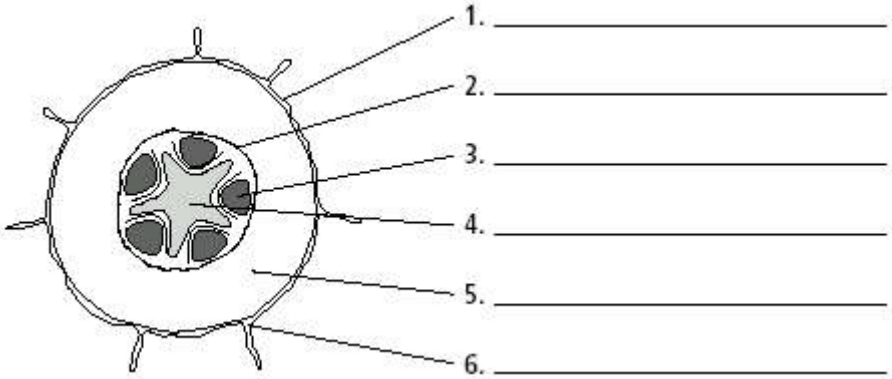

Label the diagram of the cross section of a dicot root. Use these choices:

cortex endodermis epidermis phloem root hair xylem

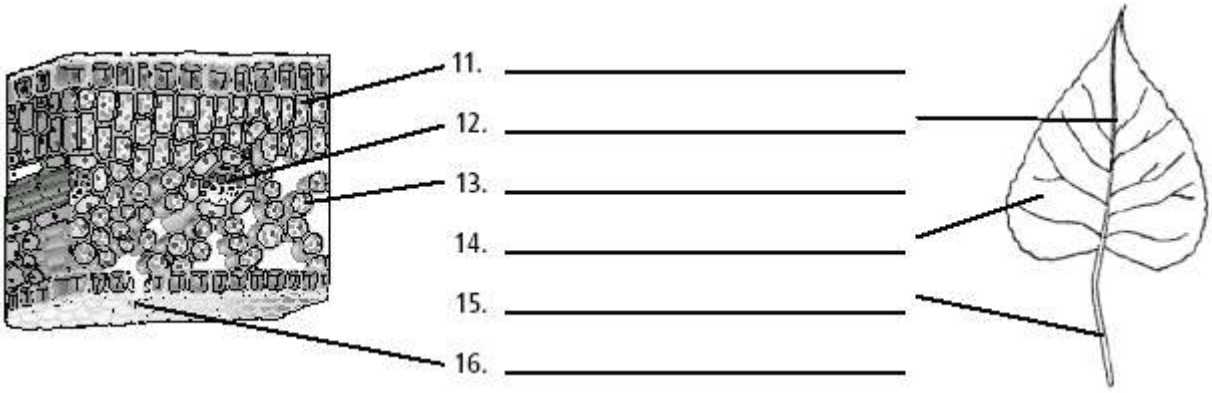

Label the diagrams of a leaf and its internal structure. Use these choices:

blade palisade mesophyll petiole spongy mesophyll stoma vascular bundle

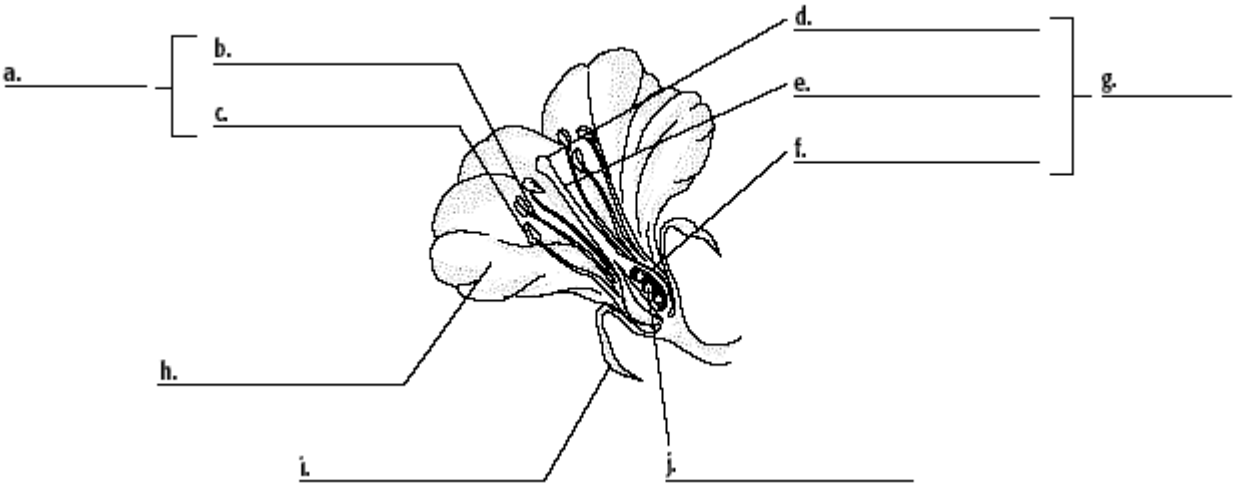

Flower

Insert the correct labels on the diagram of a flower shown below.

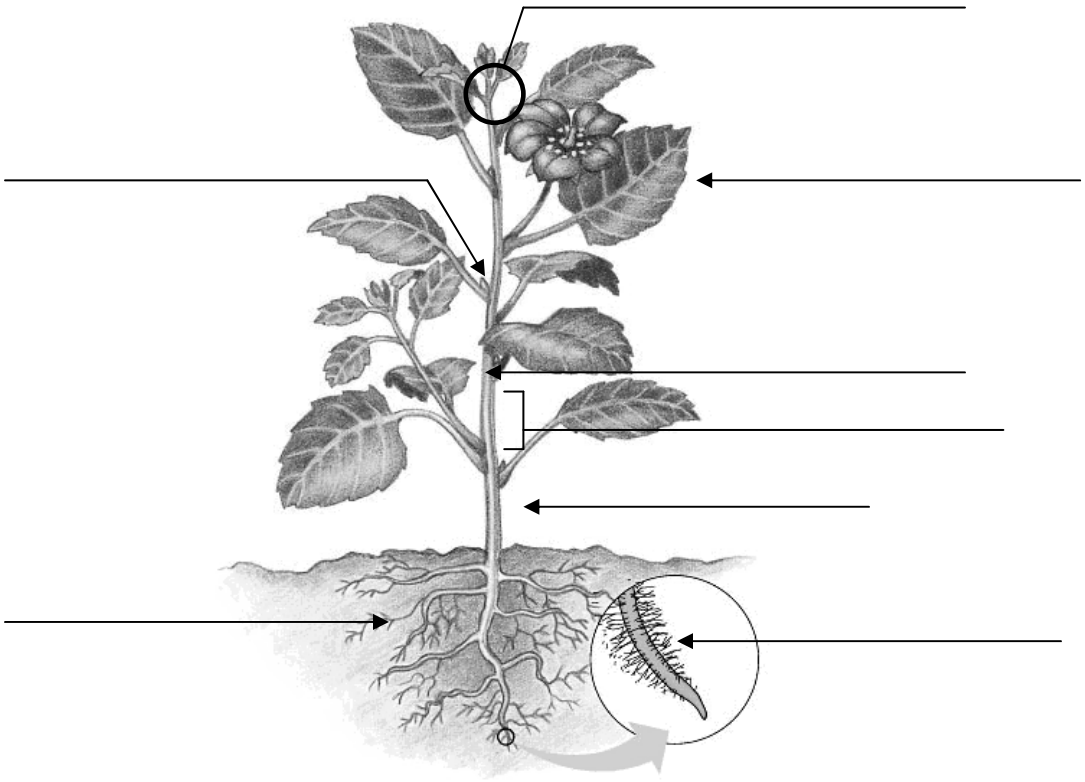

Plant Body

Insert the correct labels on the diagram of a plant shown below.

Copyright © 2003 Pearson Education, Inc., publishing as Benjamin Cummings.